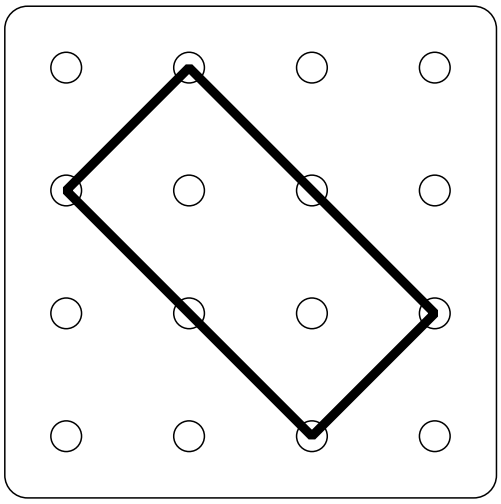

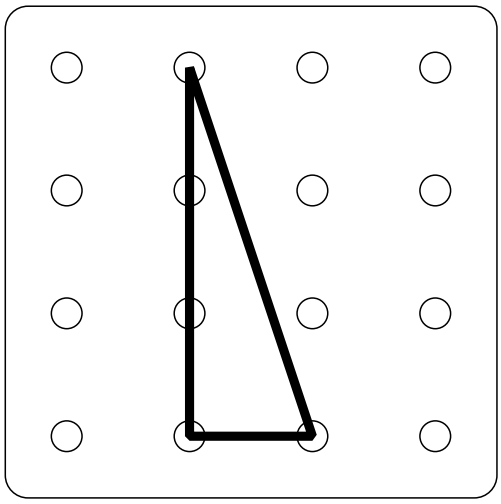

Heft vom Lineal-Profi

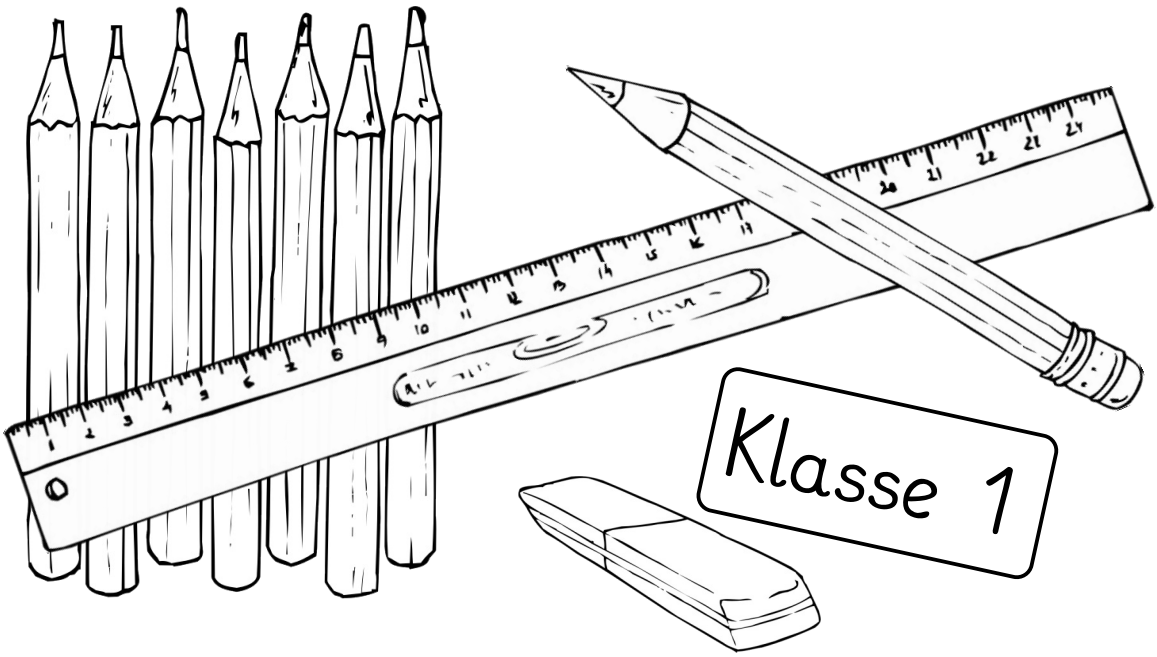

In diesem Heft sollst du alles sammeln, was du zum Zeichnen mit dem Lineal lernst. Arbeite sauber und ordentlich!

Das Heft kannst du bei der Lehrerin abgeben.

erstellt mit Worksheet Crafter

Zeichnen mit dem Lineal

Lege das Lineal auf das Papier.
Nimm einen Stift in deine Schreibhand.
Mit der anderen Hand hältst du das Lineal fest.
Pass auf, dass deine Finger unter der Kante vom Lineal liegen.
Fahre jetzt mit dem Stift an der Kante vom Lineal entlang.

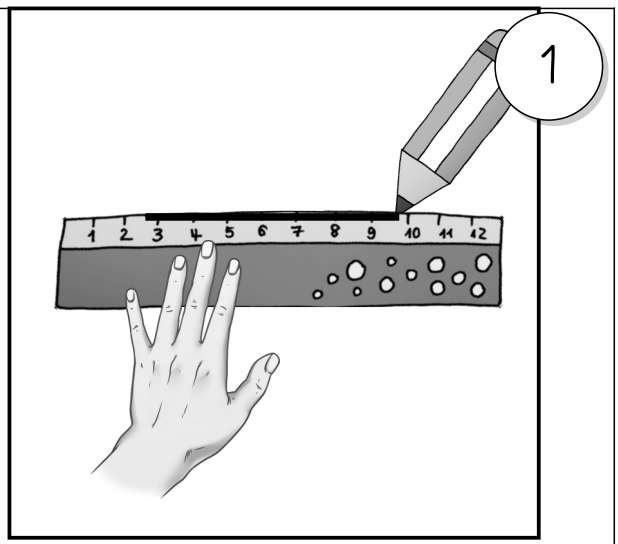

Zeichne die Linien mit dem Lineal nach!

erstellt mit Worksheet Crafter

Zeichnen mit dem Lineal

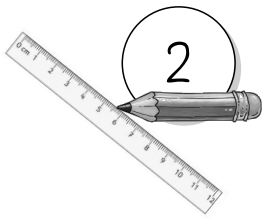

Jetzt geht es um die Ecke.
Dafür musst du das Lineal zwei oder mehr Male ansetzen.

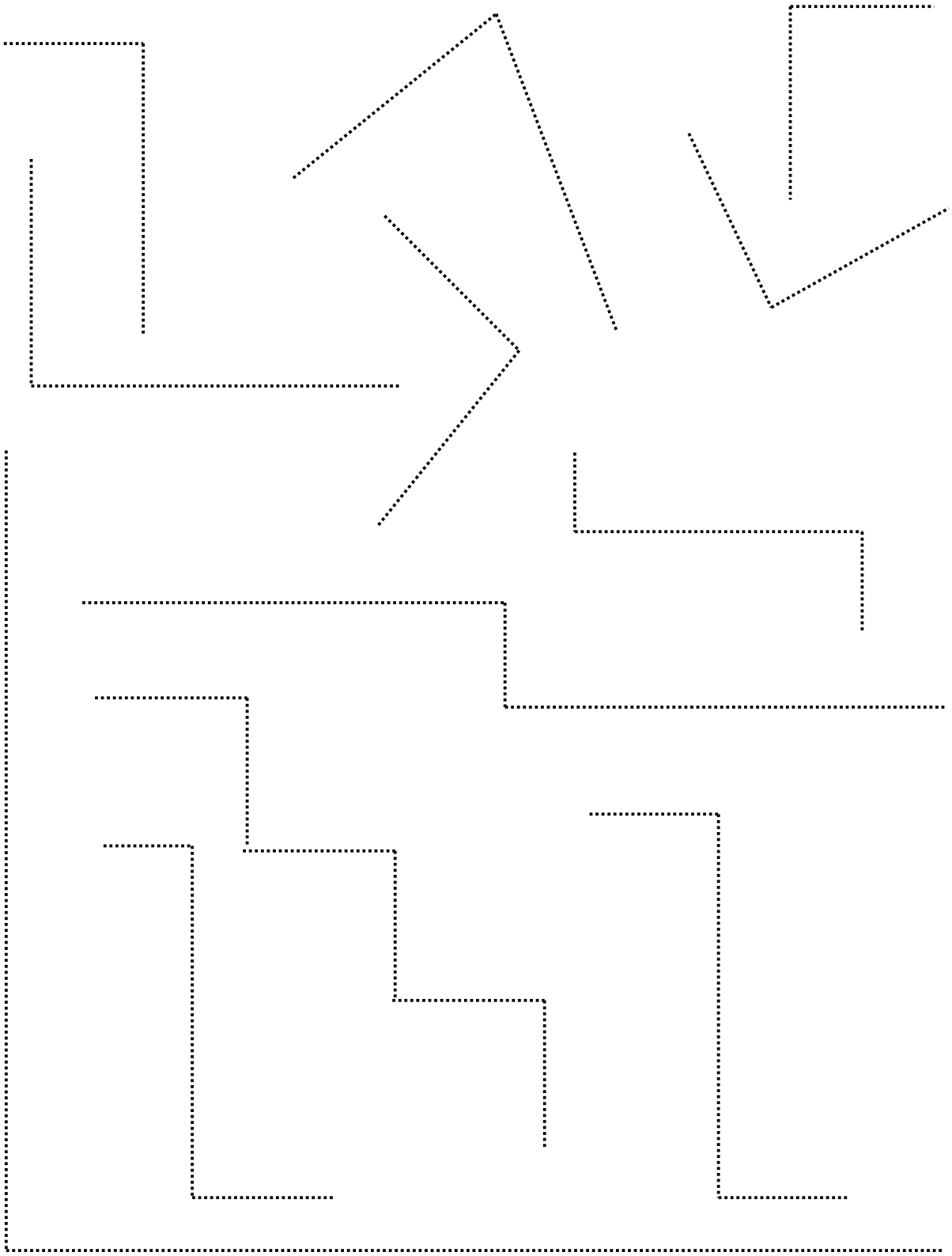

Zeichne alle Linien sauber mit dem Lineal nach!

erstellt mit Worksheet Crafter

Zeichne die Linien der Formen mit dem Lineal in der richtigen Farbe nach.

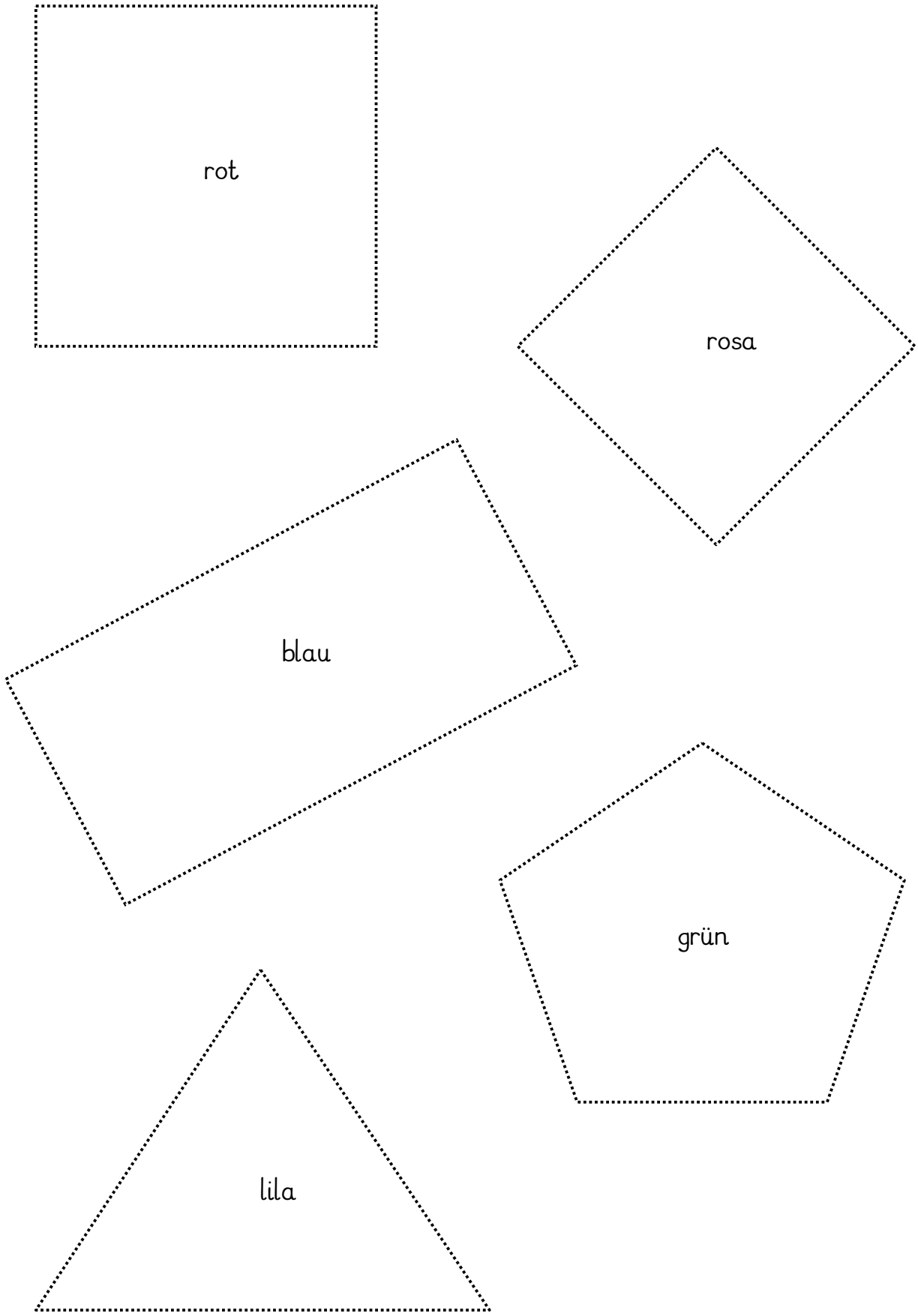

erstellt mit Worksheet Crafter

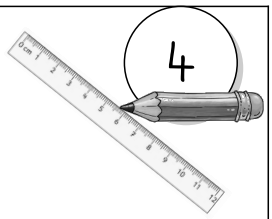

Zeichne die Linien der Formen mit dem Lineal in deiner Lieblingsfarbe nach!
Du darfst auch verschiedene Farben verwenden!

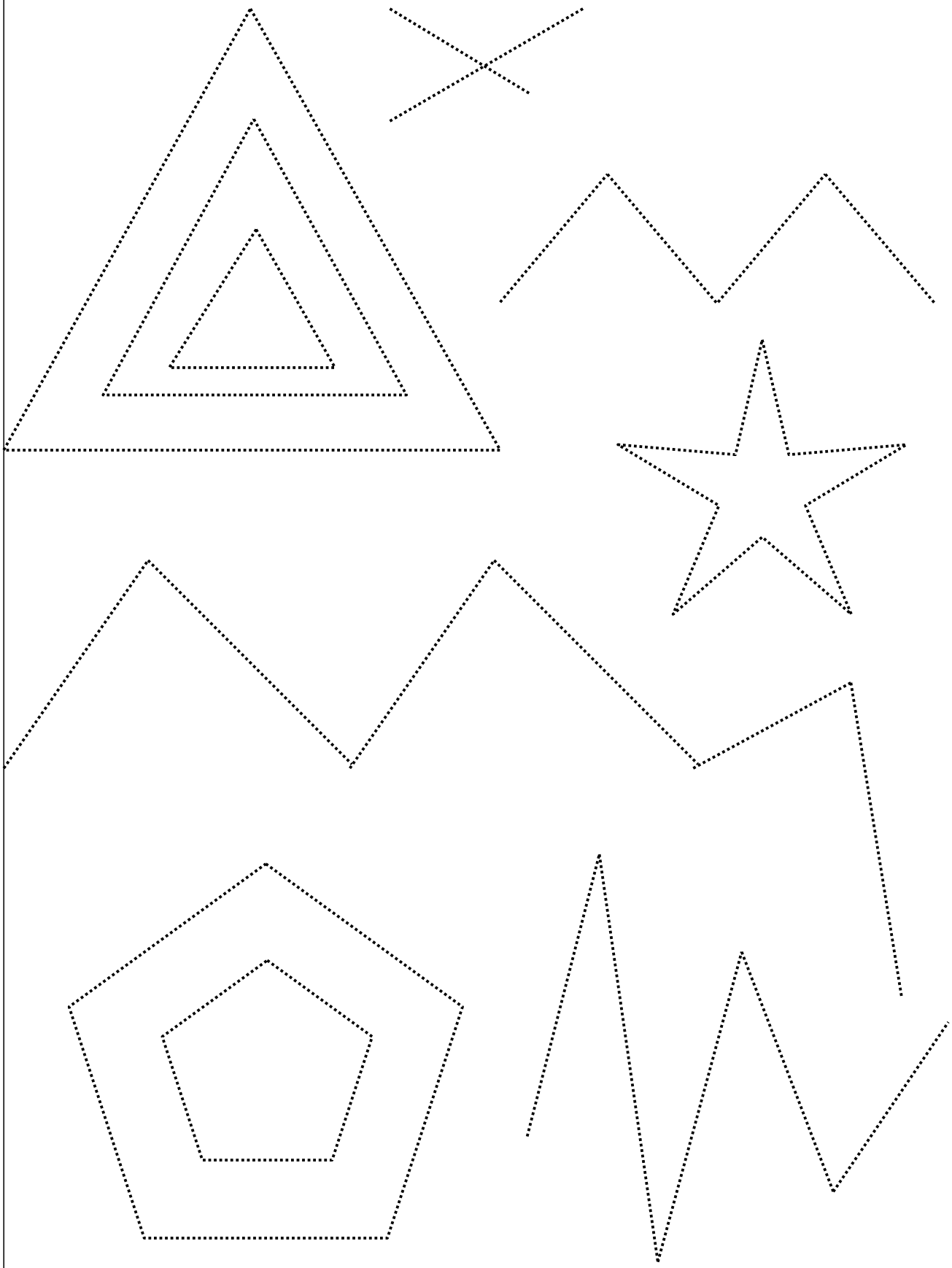

erstellt mit Worksheet Crafter

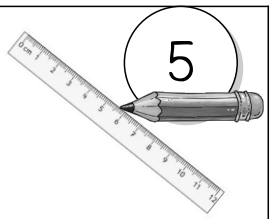

Man kann mit dem Lineal auch Linien malen, wenn keine Punktelinien da sind.

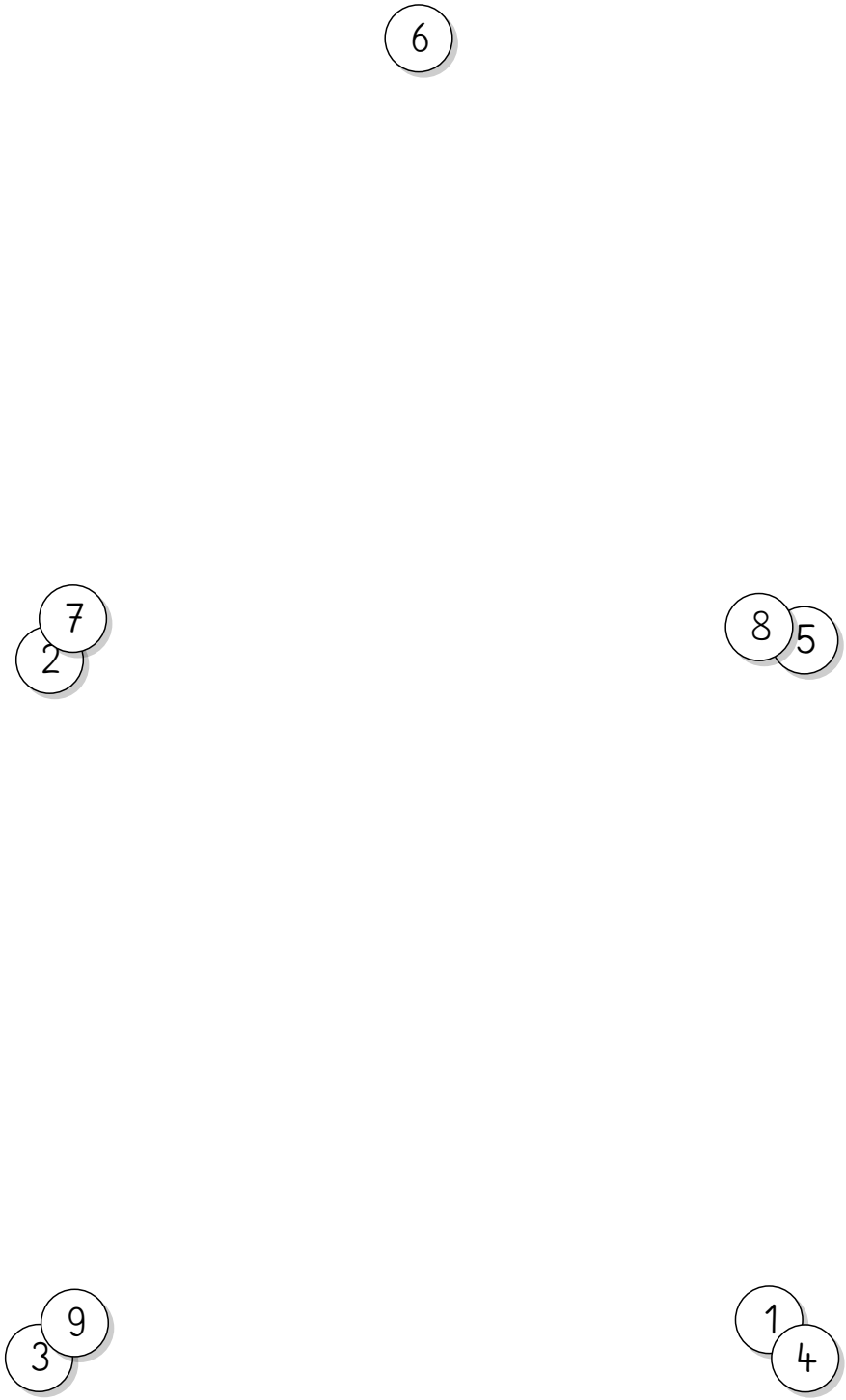

Verbinde die Punkte in der richtigen Reihenfolge mit dem Lineal!

Sprich bei jedem Strich eine Silbe:

Das ist das Haus vom Nikolaus.

erstellt mit Worksheet Crafter

Zeichnen mit dem Lineal für Profis

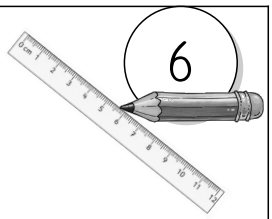

6

Male dem Teppich Fransen mit dem Lineal! Male ihn bunt aus!

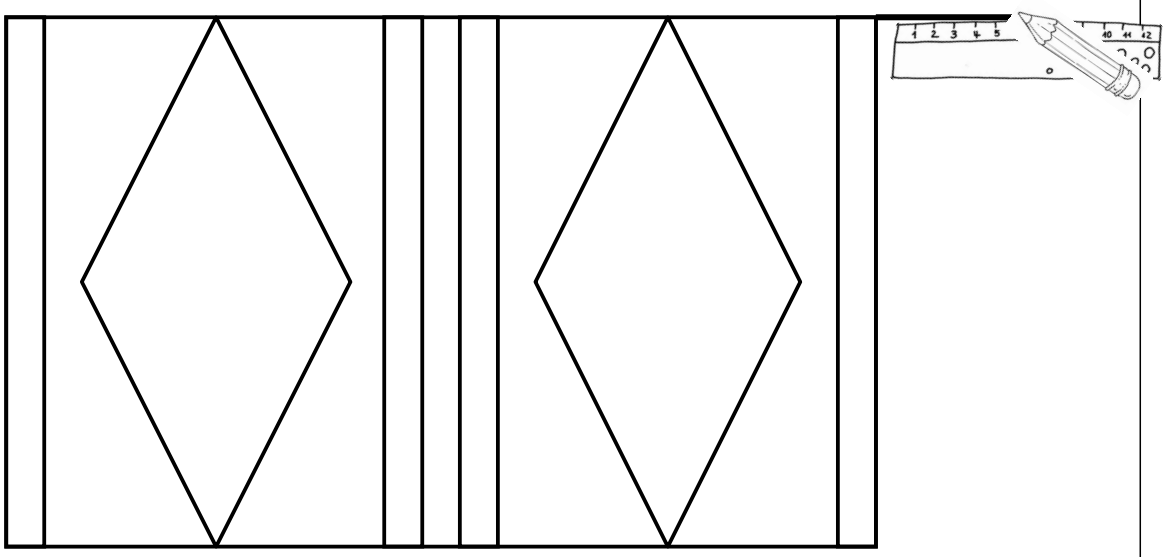

Male der Sonne Strahlen mit dem Lineal! Male sie an!

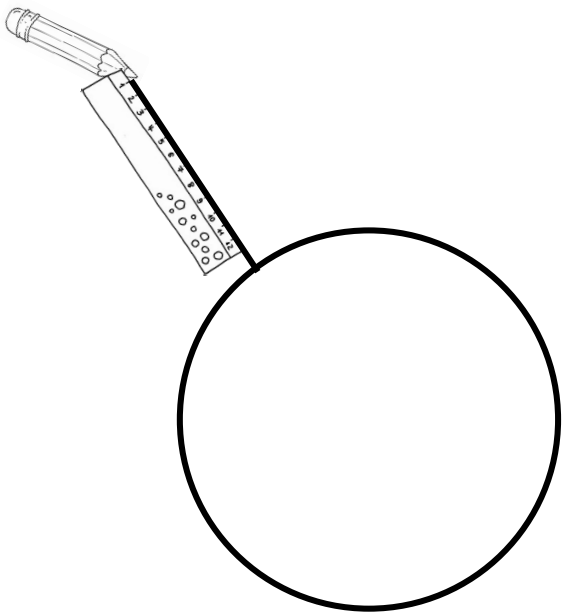

Zeichnen mit dem Lineal für Profis

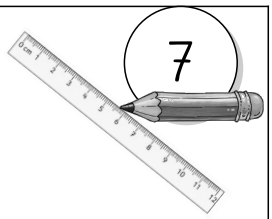

7

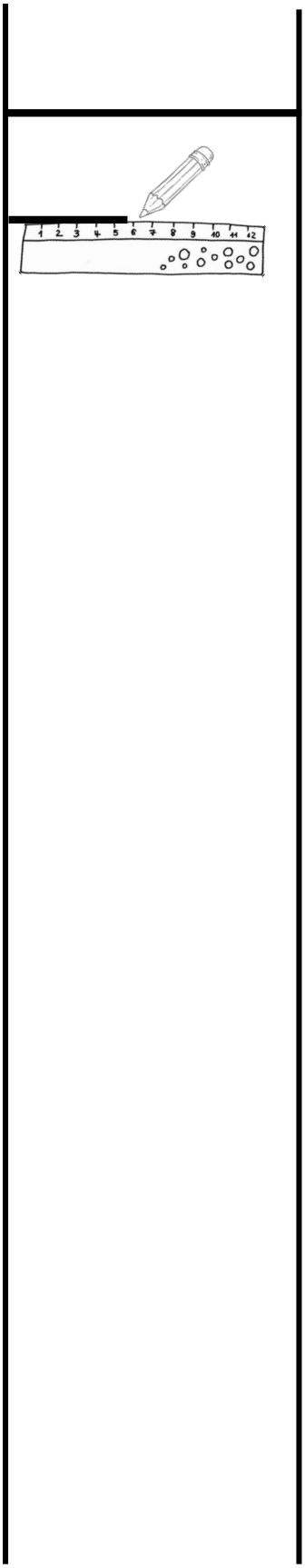

Male der Leiter die fehlenden Sprossen mit dem Lineal!

Meine Treppe

Male die Treppe mit dem Lineal nach!
Male oben eine eigene Treppe!

erstellt mit Worksheet Crafter

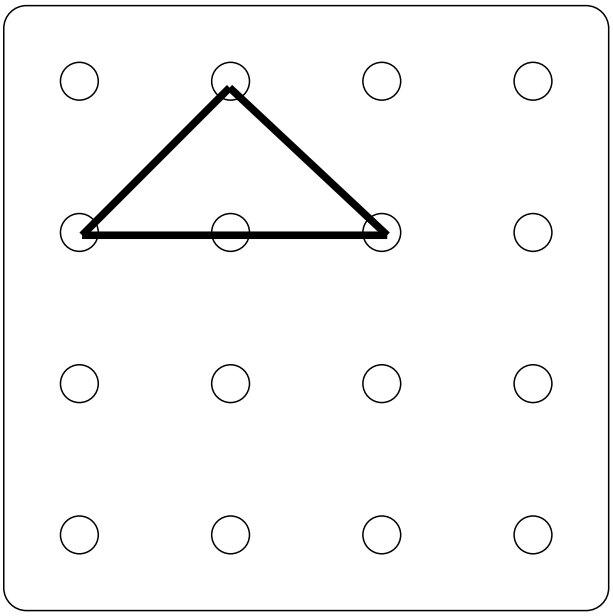

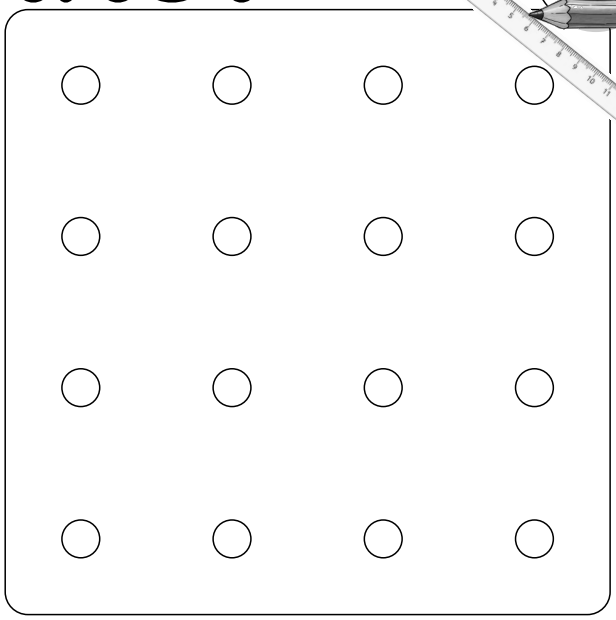

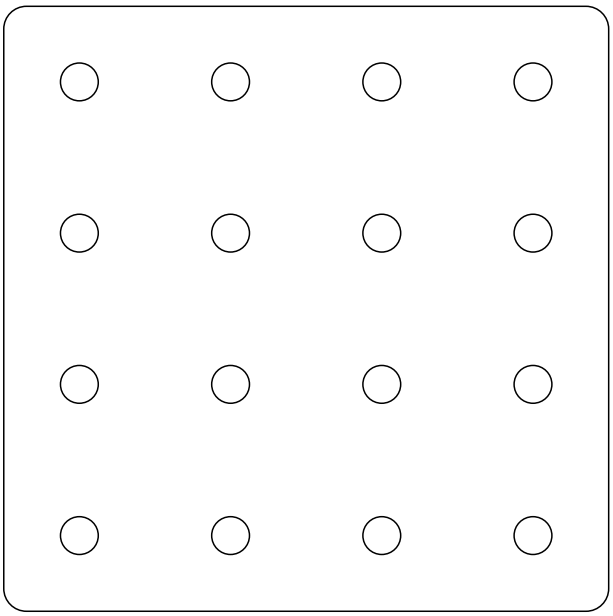

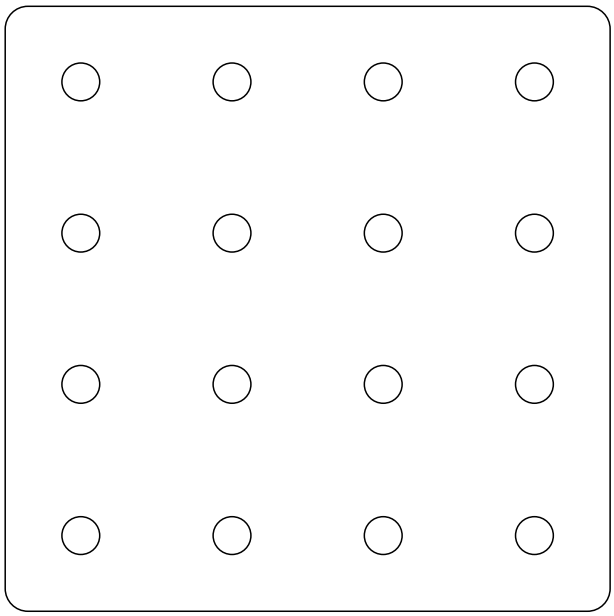

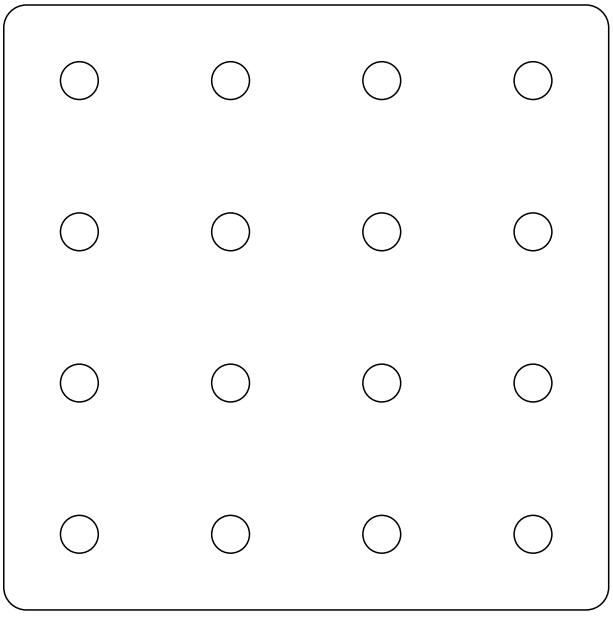

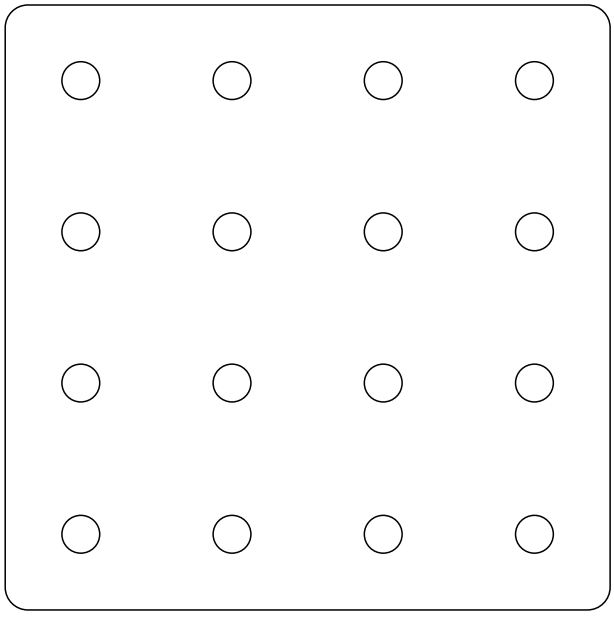

Zeichne verschiedene Dreiecke! Sie müssen von Punkt zu Punkt gehen und dürfen nicht dazwischen enden! Wie viele findest du?

8

erstellt mit Worksheet Crafter

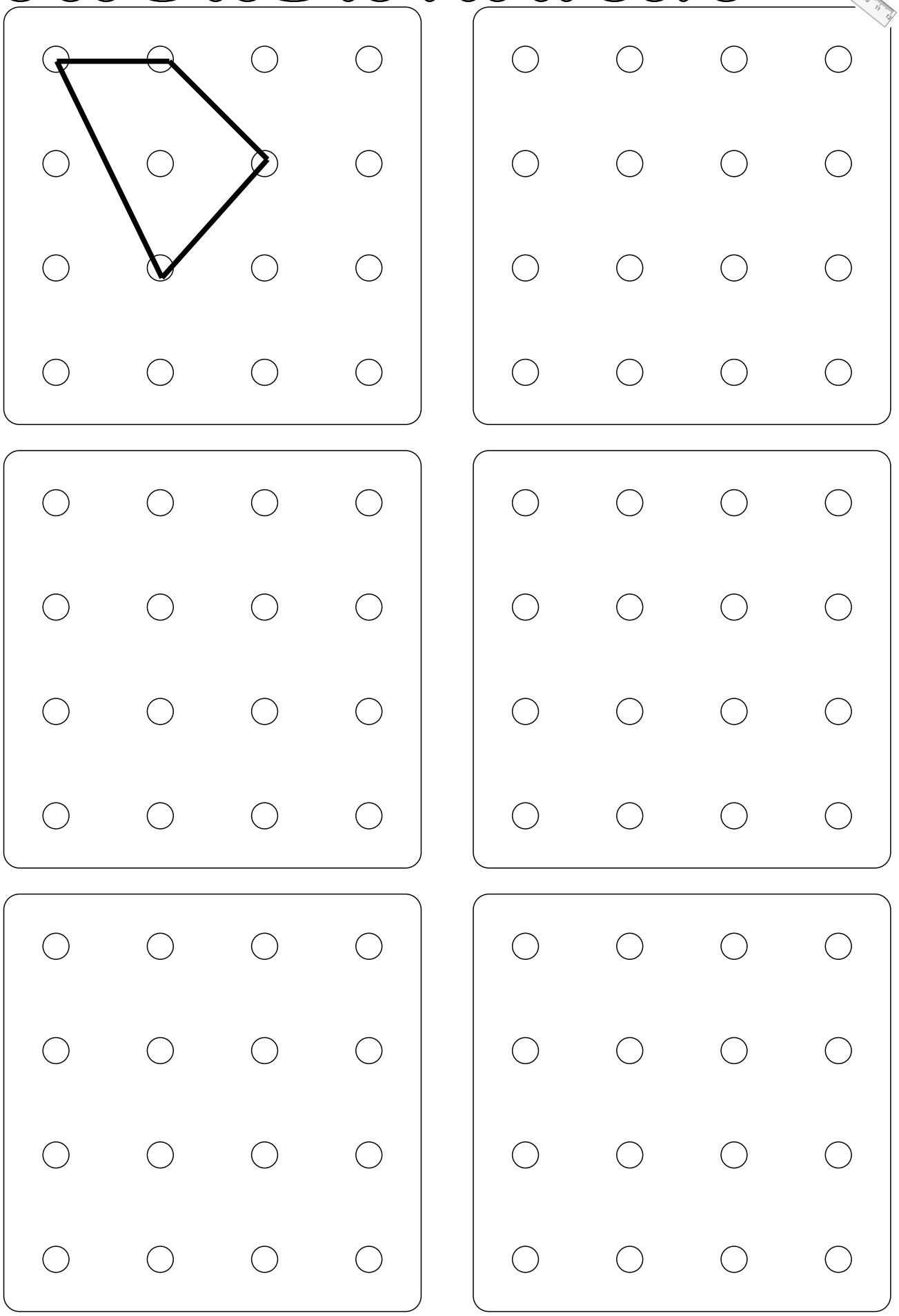

Zeichne verschiedene Vierecke! Sie müssen von Punkt zu Punkt gehen und dürfen nicht dazwischen enden! Es sollen keine Quadrate sein.!

erstellt mit Worksheet Crafter

Zeichne die Bilder genau nach!
Zähle dazu die Punkte! Verwende das Lineal!

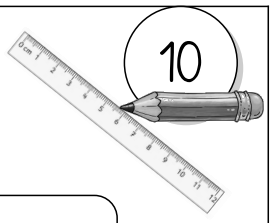

10

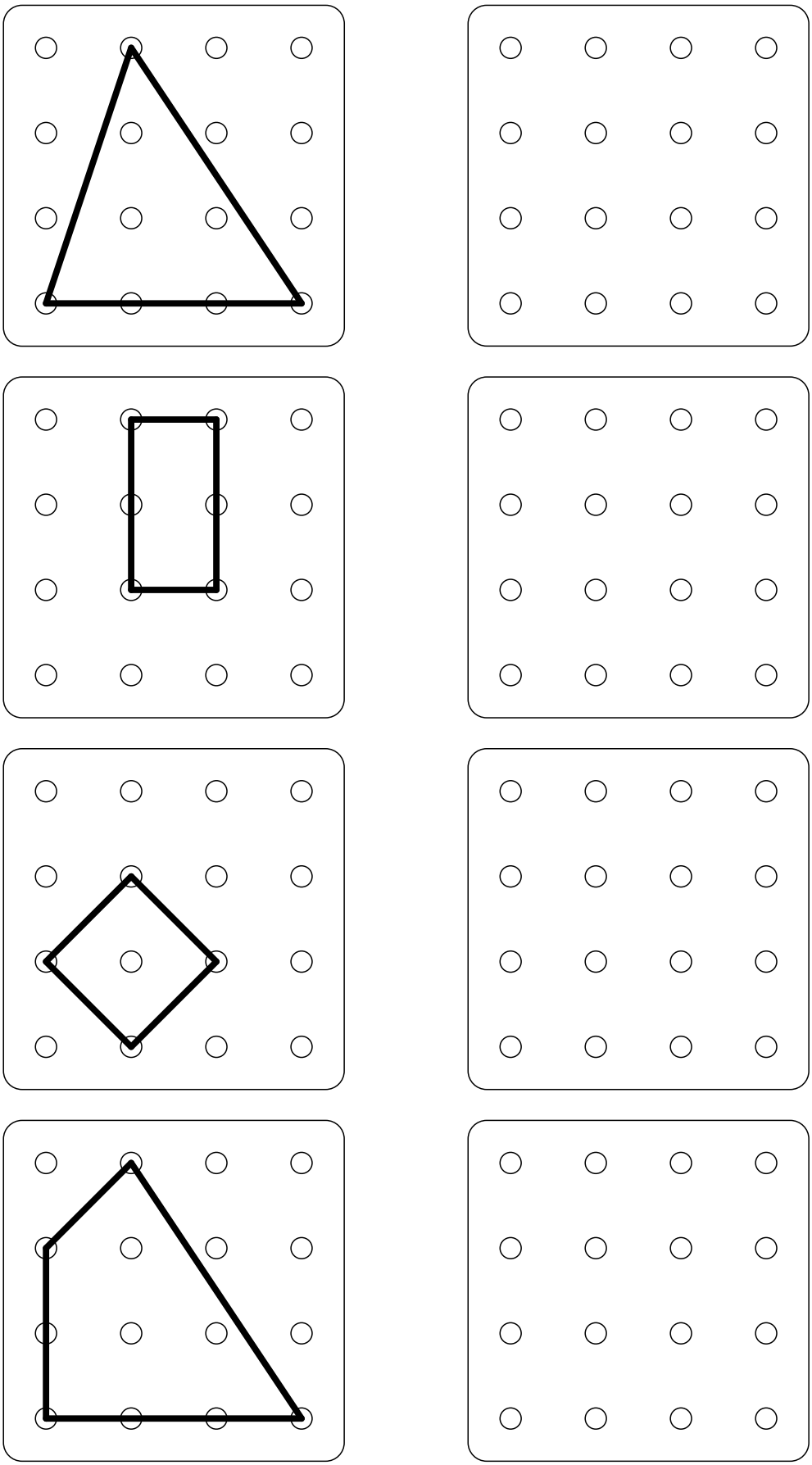

erstellt mit Worksheet Crafter

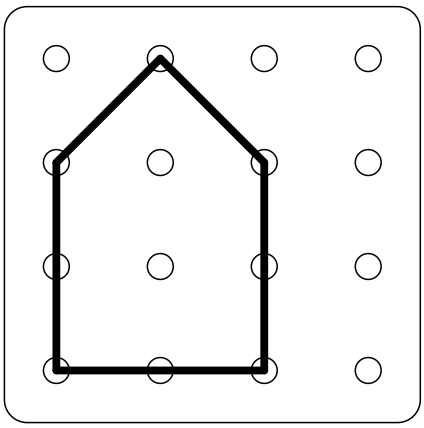

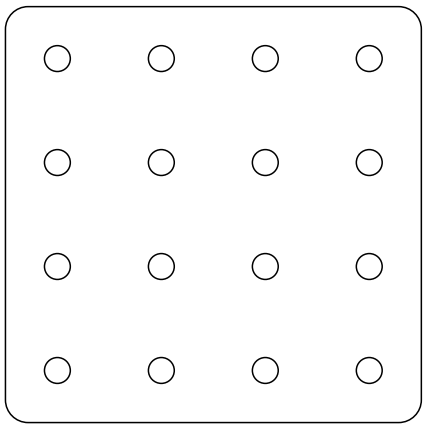

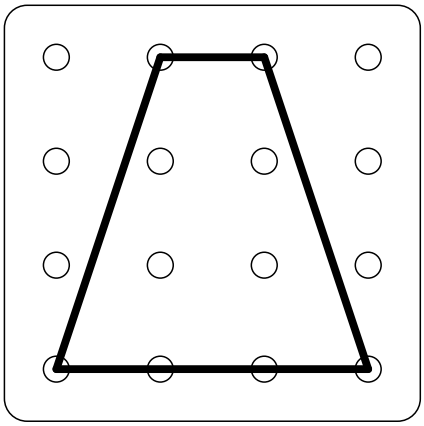

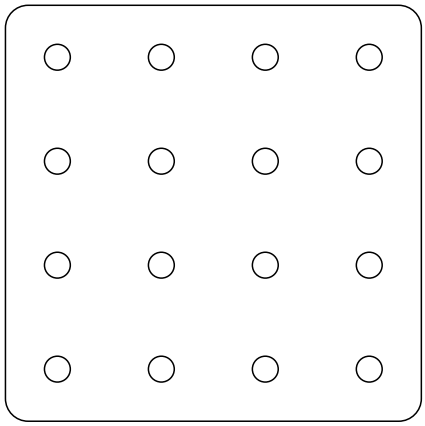

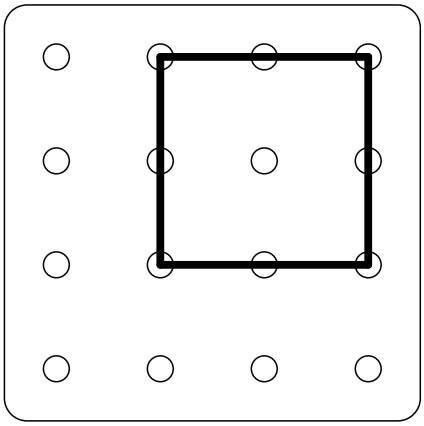

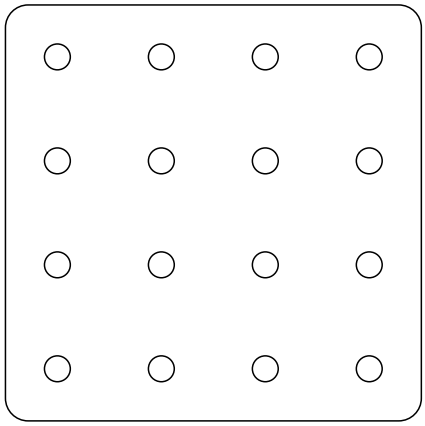

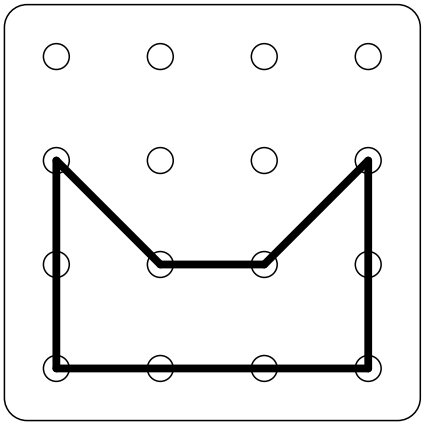

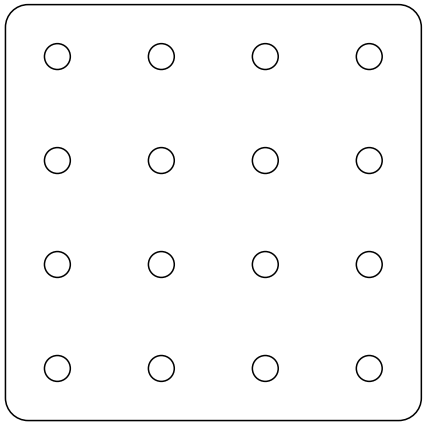

Zeichne die Bilder genau nach!
Zähle dazu die Punkte! Verwende das Lineal!

erstellt mit Worksheet Crafter

Zeichne die Bilder genau nach!
Zähle dazu die Punkte! Verwende das Lineal!

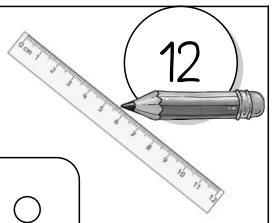

12

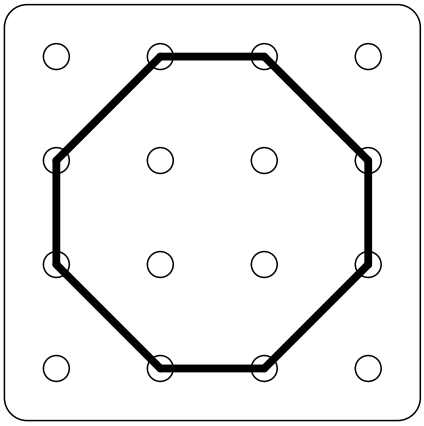

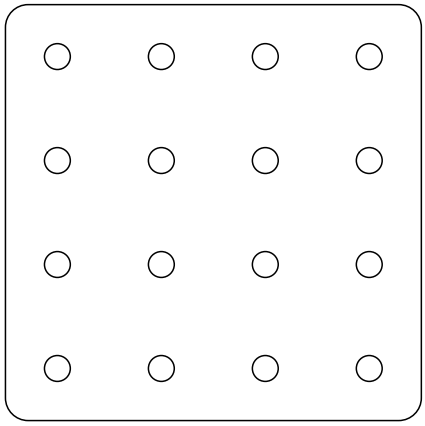

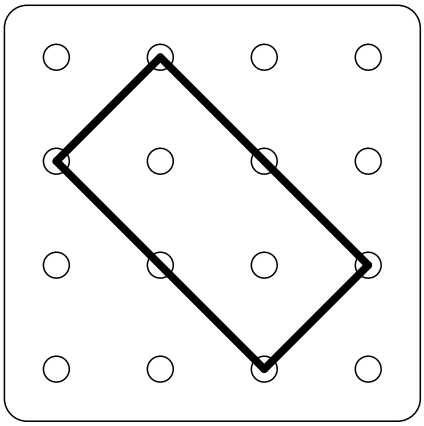

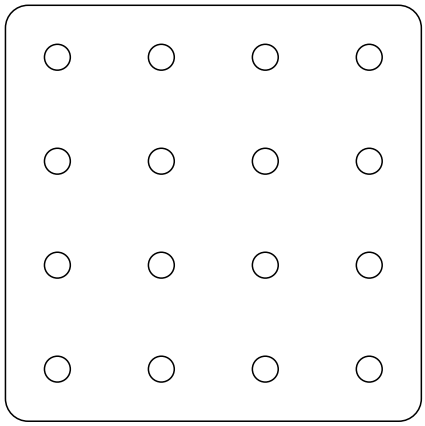

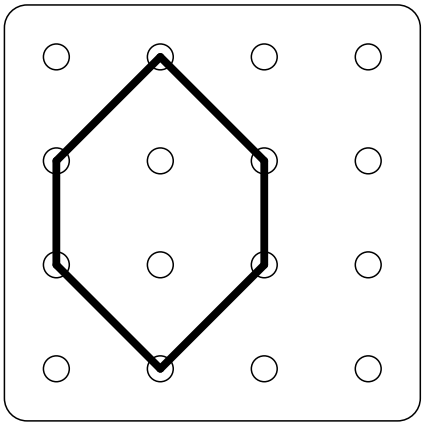

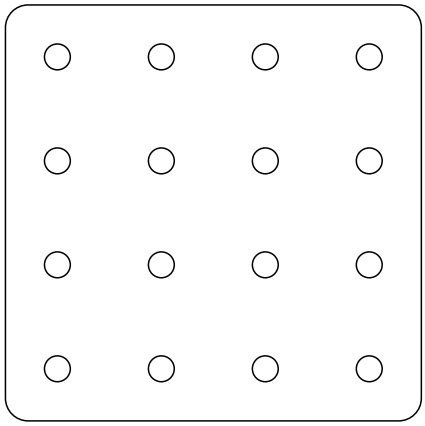

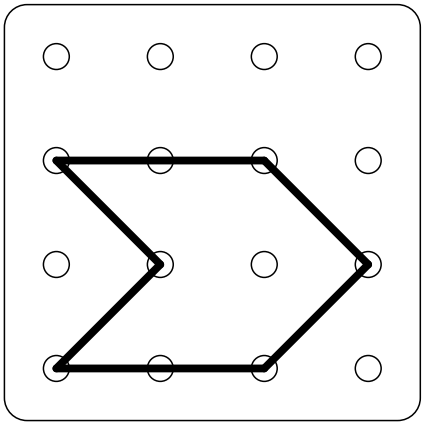

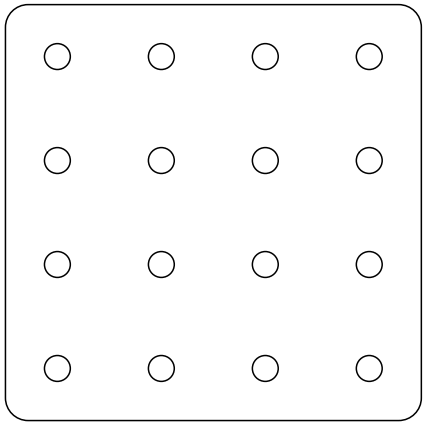

erstellt mit Worksheet Crafter

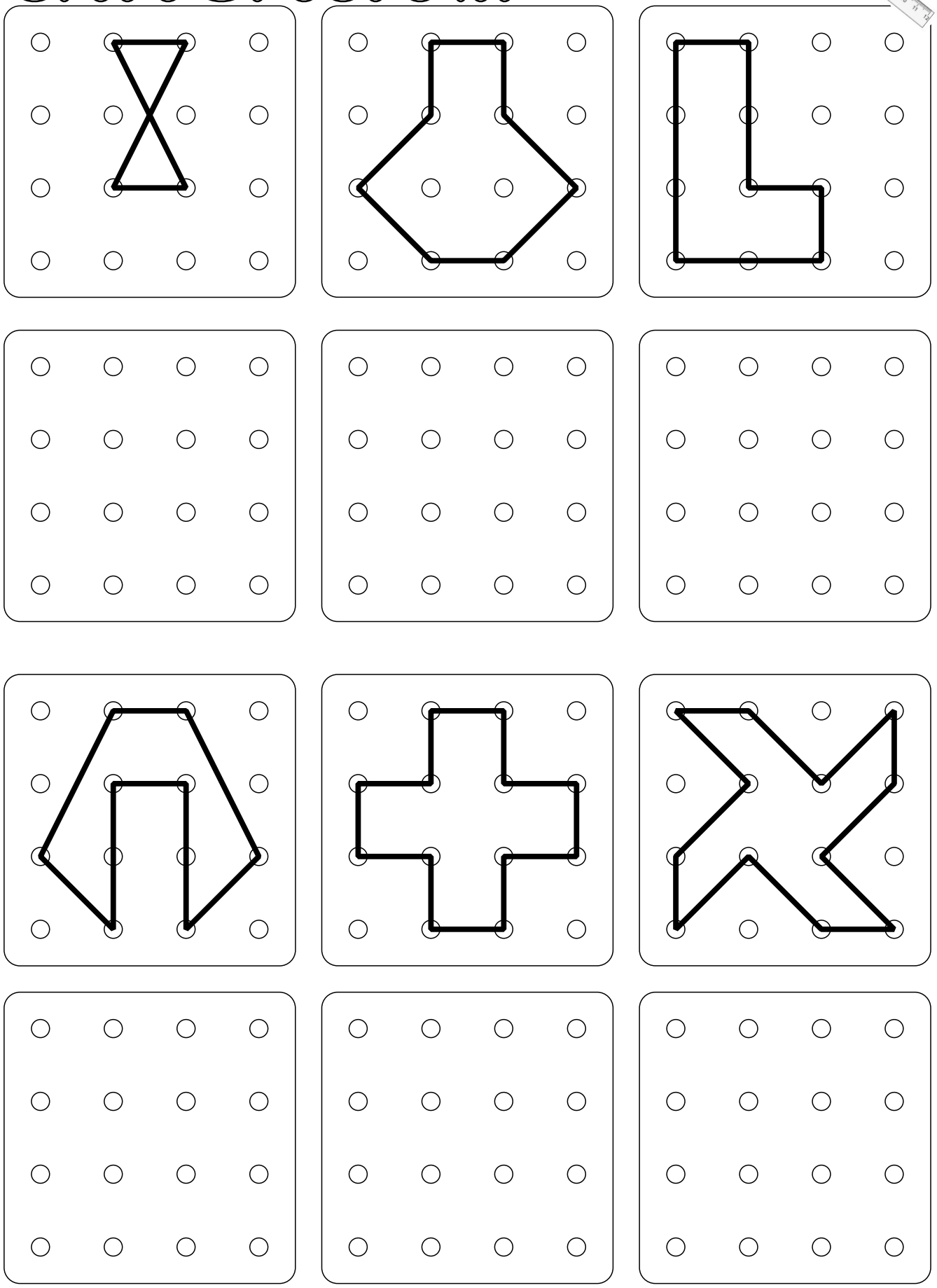

Zeichne die Bilder genau in das Feld unter dem Bild ab!
Zähle dazu die Punkte! Verwende das Lineal!

erstellt mit Worksheet Crafter

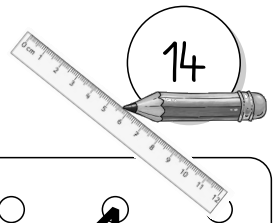

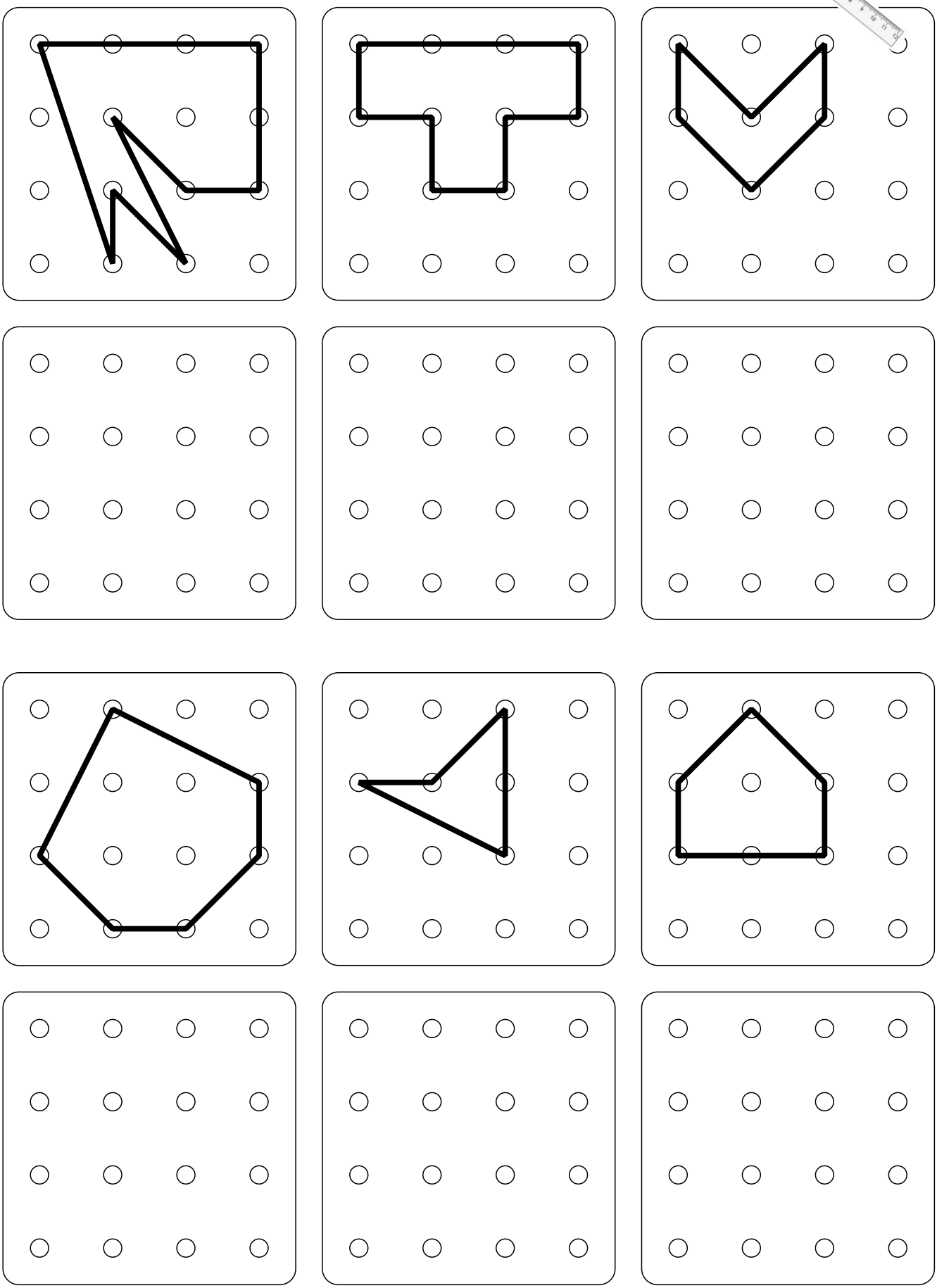

Zeichne die Bilder genau in das Feld unter dem Bild ab!
Zähle dazu die Punkte! Verwende das Lineal!

erstellt mit Worksheet Crafter

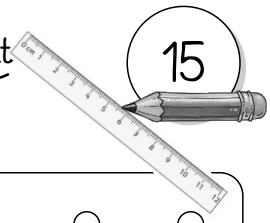

Zeichne deinen Namen mit dem Lineal. Zeichne von Punkt zu Punkt.
Jeder Buchstabe kommt in ein eigenes Feld.

15

erstellt mit Worksheet Crafter

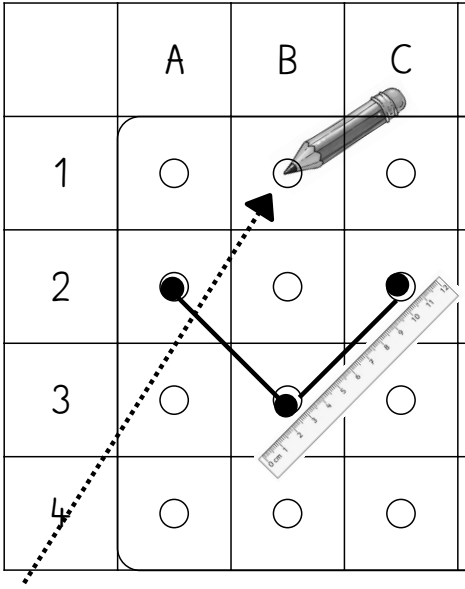

Male die angegebenen Punkte an! Verbinde sie mit dem Lineal!

	A	B	C	D
1	○	○	○	○
2	○	○	○	○
3	○	○	○	○
4	○	○	○	○

1B, 2A, 2C, 3B

	A	B	C	D
1	○	○	○	○
2	○	○	○	○
3	○	○	○	○
4	○	○	○	○

1A, 1C, 3C, 3A

	A	B	C	D
1	○	○	○	○
2	○	○	○	○
3	○	○	○	○
4	○	○	○	○

1D, 3B, 4D

	A	B	C	D
1	○	○	○	○
2	○	○	○	○
3	○	○	○	○
4	○	○	○	○

3A, 1C, 2D, 4B

Überlege dir zwei Figuren! Schreibe die Eckpunkte auf!

	A	B	C	D
1	○	○	○	○
2	○	○	○	○
3	○	○	○	○
4	○	○	○	○

	A	B	C	D
1	○	○	○	○
2	○	○	○	○
3	○	○	○	○
4	○	○	○	○

erstellt mit Worksheet Crafter

Male die Eckpunkte rot an! Schreibe auf, wie viele Ecken jede Figur hat!

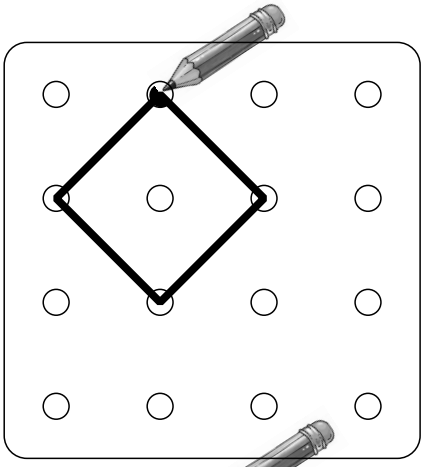

4

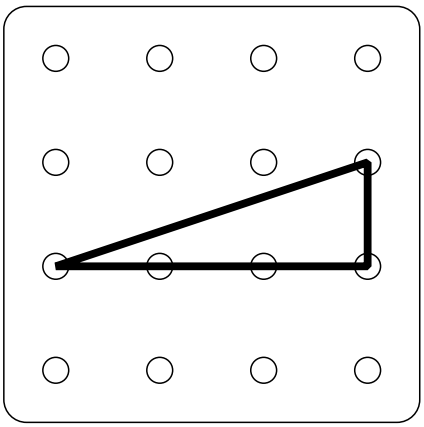

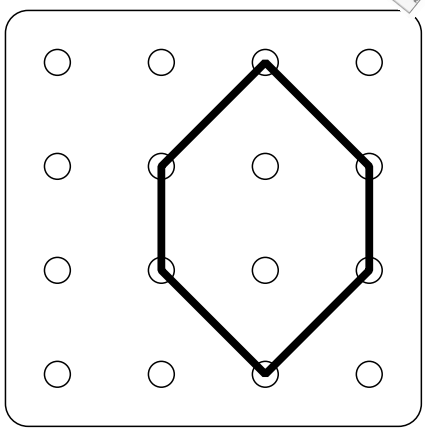

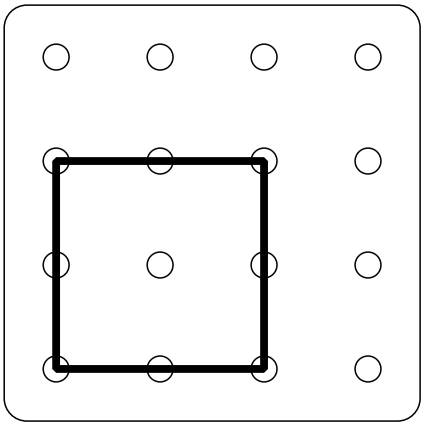

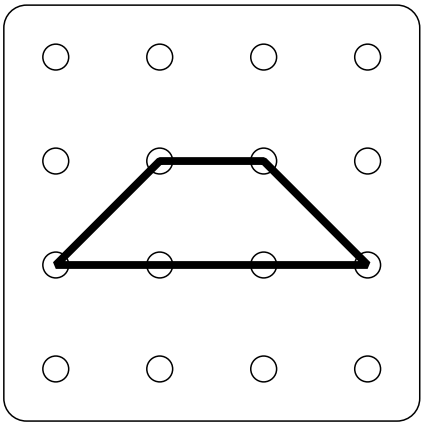

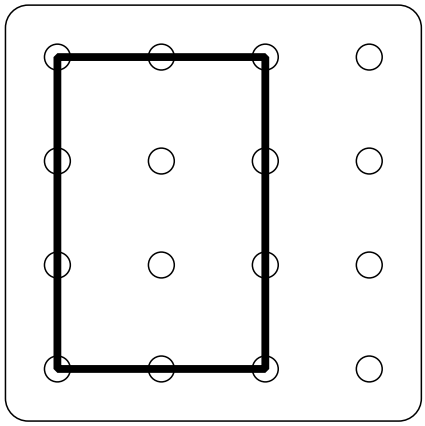

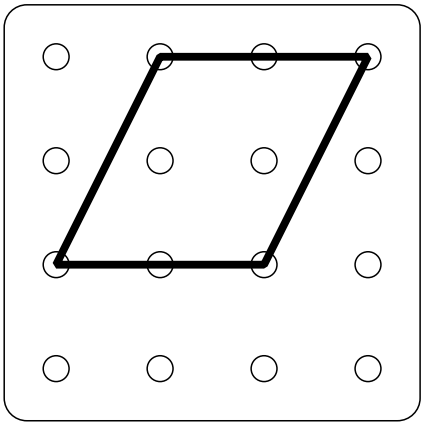

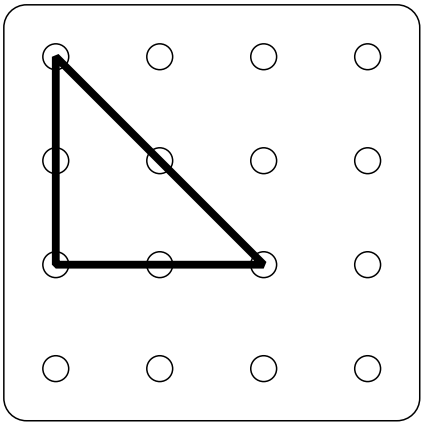

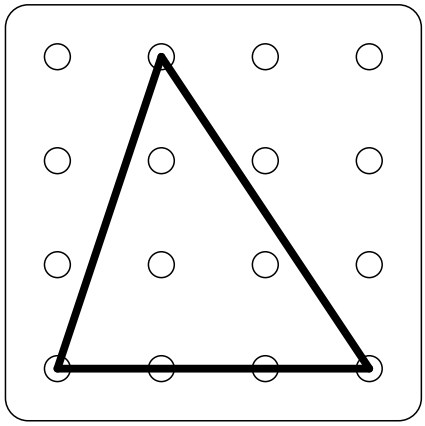